Reading and plotting coordinates on L-shaped axis

Name:	Class:	Date:

Mark	/ 8	%

1)

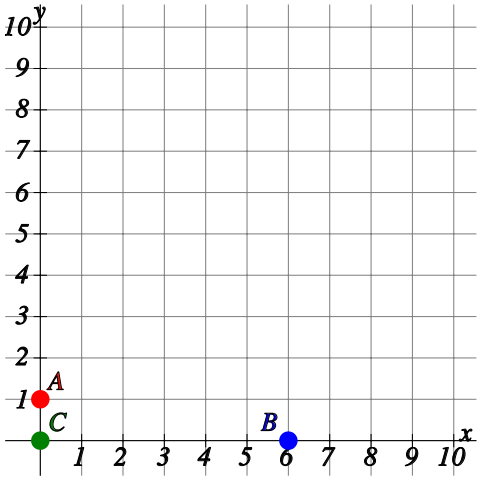

Find the coordinates of the following points. [1]

A: (____ , ____) B: (____ , ____) C: (____ , ____)

Copyright Mathster.com 2014. Licensed by Your School with permission to redistribute

2)

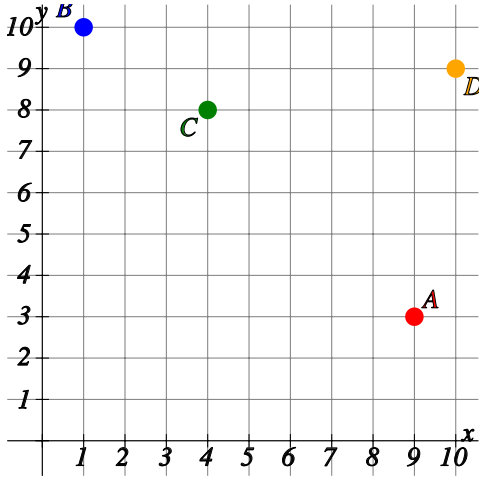

Find the coordinates of the following points. [1]

A: (____ , ____) B: (____ , ____)

C: (____ , ____) D: (____ , ____)

3)

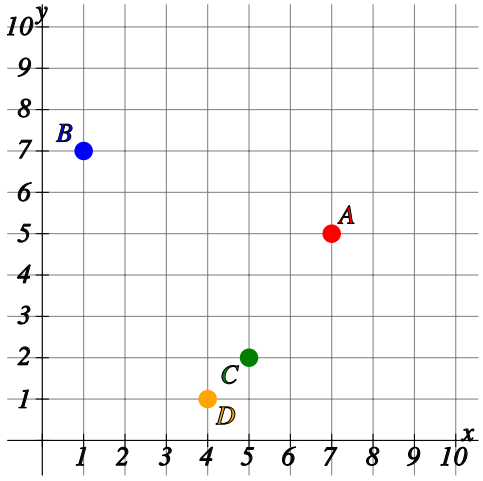

Find the coordinates of the following points. [1]

A: (____ , ____) B: (____ , ____)

C: (____ , ____) D: (____ , ____)

Copyright Mathster.com 2014. Licensed by Your School with permission to redistribute

4)

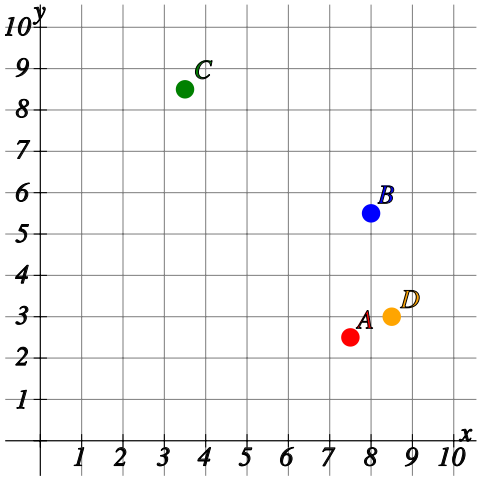

Find the coordinates of the following points. [1]

A: (☐ , ☐) B: (☐ , ☐)

C: (☐ , ☐) D: (☐ , ☐)

5)

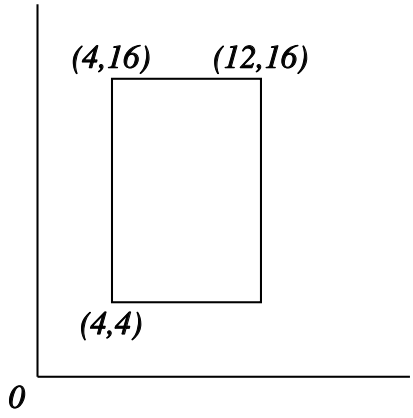

What are the coordinates of the missing point on the rectangle? [1]

(☐ , ☐)

Copyright Mathster.com 2014. Licensed by Your School with permission to redistribute

6)

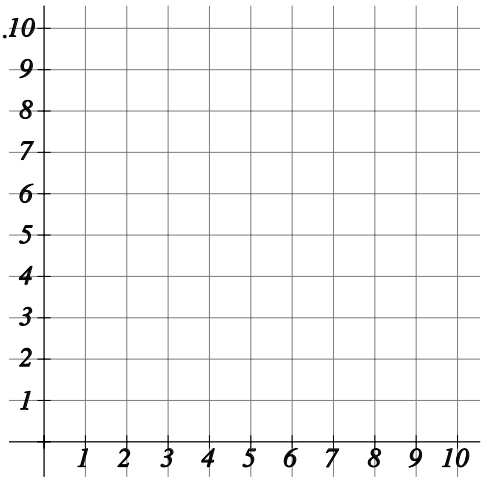

Plot the points (0,10), (5,0) and (0,0) on the grid below.

[1]

7)

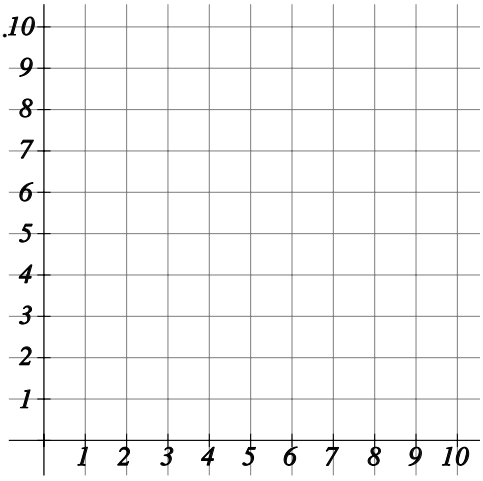

Plot the points (6,5), (4,6), (10,3) and (9,9) on the grid below.

[1]

8)

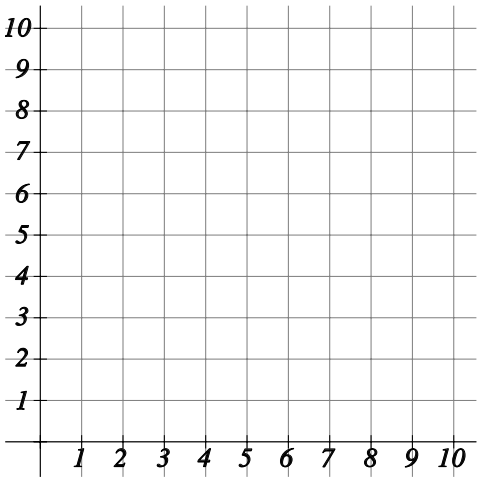

Plot the points (1.5,0.5), (7,7.5), (8.5,3.5) and (7.5,2) on the grid below.

[1]

Copyright Mathster.com 2014. Licensed by Your School with permission to redistribute

Solutions for the assessment Reading and plotting coordinates on L-shaped axis

1) A(0,1), B(6,0), C(0,0)

2) A(9,3), B(1,10), C(4,8), D(10,9)

3) A(7,5), B(1,7), C(5,2), D(4,1)

4) A(7.5,2.5), B(8,5.5), C(3.5,8.5), D(8.5,3)

5) (12,4)

6)

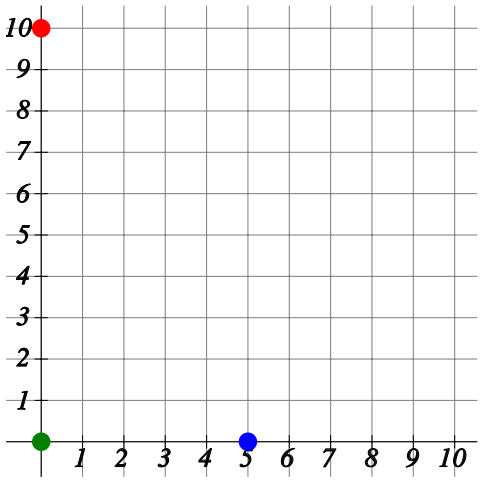

(0,10), (5,0) and (0,0)

7)

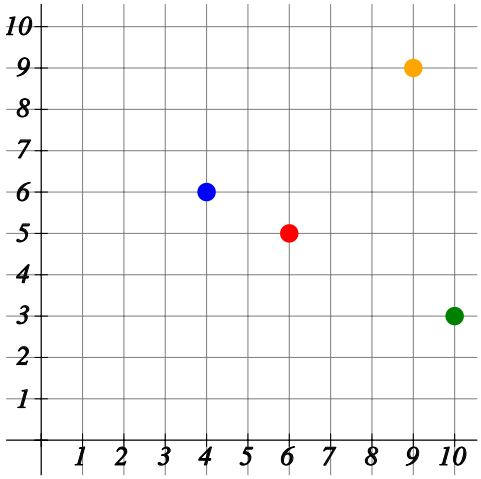

(6,5), (4,6), (10,3) and (9,9)

Copyright Mathster.com 2014. Licensed by Your School with permission to redistribute

8)

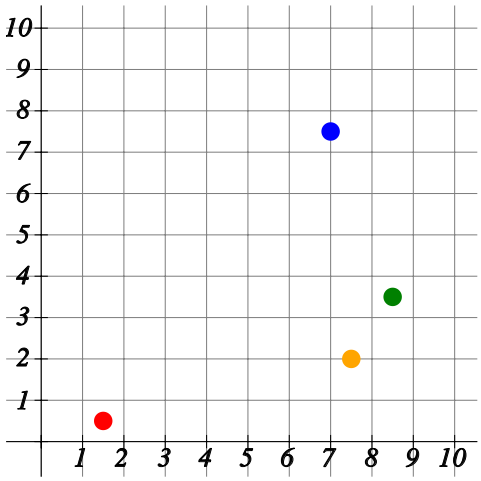

(1.5,0.5), (7,7.5), (8.5,3.5) and (7.5,2)

Copyright Mathster.com 2014. Licensed by Your School with permission to redistribute